BASANT VALLEY PUBLIC SCHOOL
PLOT NO -119, SEC - 46, GURGAON
REVISION WORKSHEET - 2018-19
SUBJECT - Maths

CLASS - 3rd

Q.1. Arrange the column & add -

1) 1095 and 2345

2) 6374 and 2518

Q.2. Arrange the column & subtract -

1) 3569 and 6007

2) 2526 and 8431

Q.3. A supermarket sells 1048 eggs in the first week and 1536 in the second week of March. How many eggs does the supermarket sell in total?

_____

_____

_____

_____

Q.4. Maya's mother had Rs. 9730 in her bank account. She takes out Rs. 5550 to buy things. How much money is left in her bank account?

_____

_____

_____

Q.5.

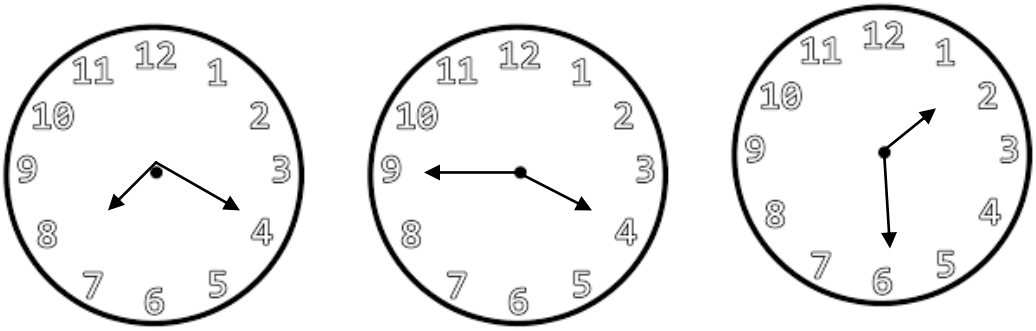

Write the time -

_____ _____ _____

Q.6.

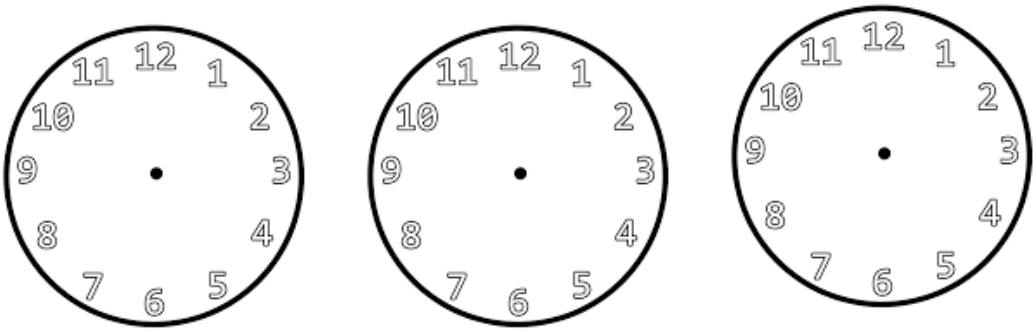

Draw the hands to indicate the time and also write the time.

Quarter past 8 quarter to 9 10 minutes past 10

Q.7.

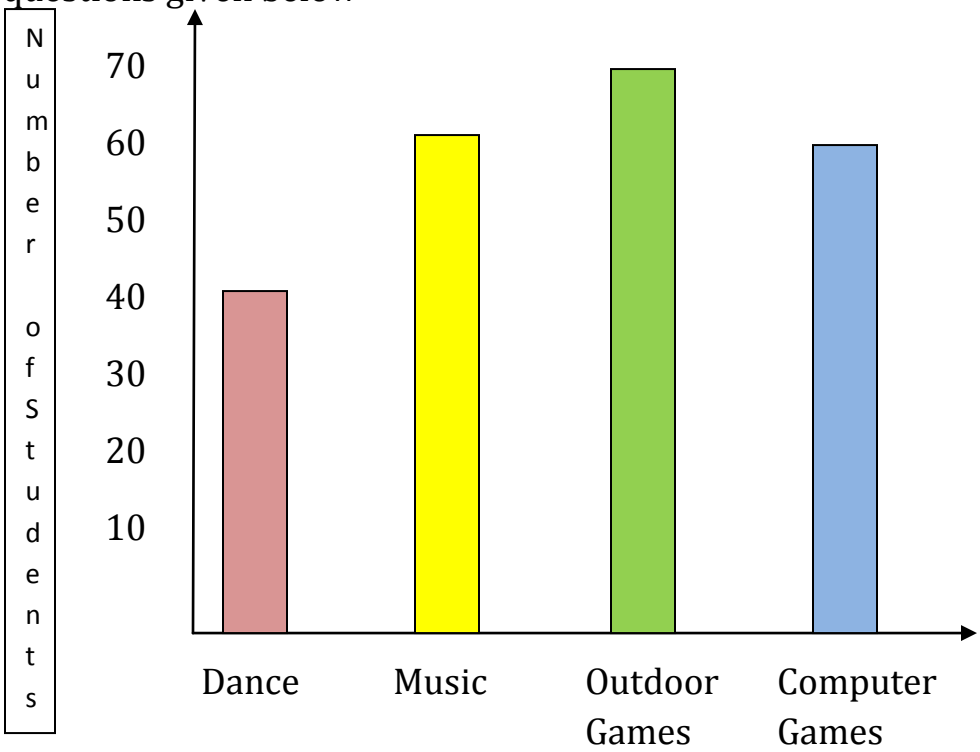

Student of class 3rd was asked about their hobbies. Look at the bar graph and answer the questions given below -

a) Which is the least popular hobby? _____

b) Which two hobbies are equally popular? _____ and _____

c) How many students like outdoor games as a hobby? _____

d) Write true or false -

1) Number of students who like outdoor games is equal to the number of students who like music. ( )

2) Number of students who like dance as a hobby is half of the number of students who like outdoor games. ( )

3) Number of students who like computer games is 60. ( )